Yearly assessment

Name : _____

Number and Place Value

1a Colour 17 squares.

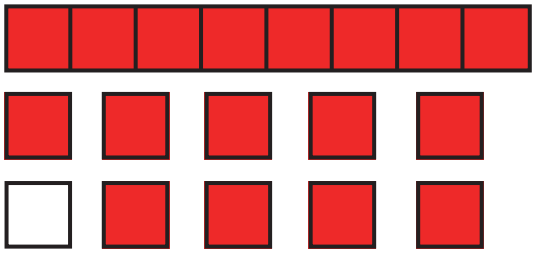

b Colour 19 squares.

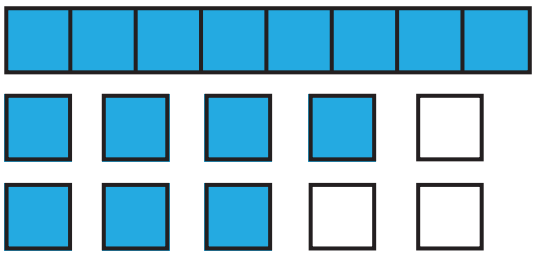

2

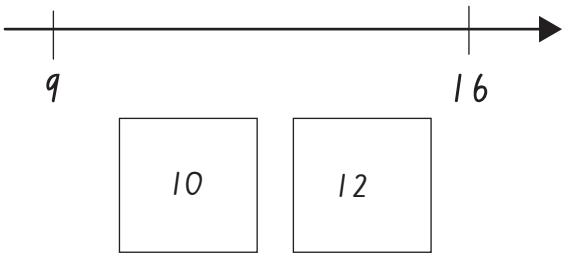

Write two numbers that are between the numbers on the line.

3 Order the numbers from smallest to largest.

17 15 18 15 17 18

4 Write the number twenty in the box.

20

ISBN: 978-0-521-74547-5
© Natasha Gillard 2012 Cambridge University Press
Photocopying is restricted under law and this material must not be transferred to another party.

Addition and Subtraction

5 Complete these additions.

a 3 and 3 equals 6

b 7 and 0 equals 7

c 2 and 8 equals 10

6 Cross off 2 of each animal and write the new totals.

a

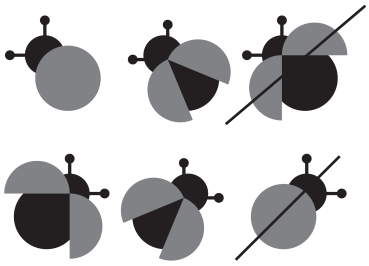

4

b

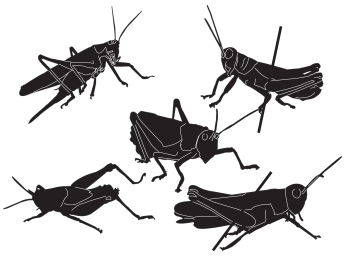

3

c

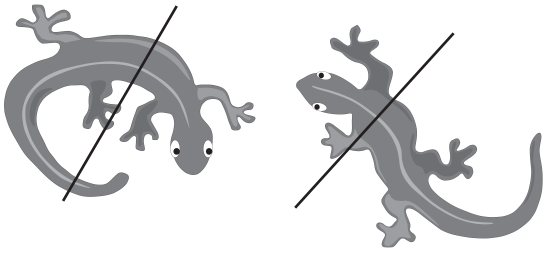

0

Multiplication and Division

7

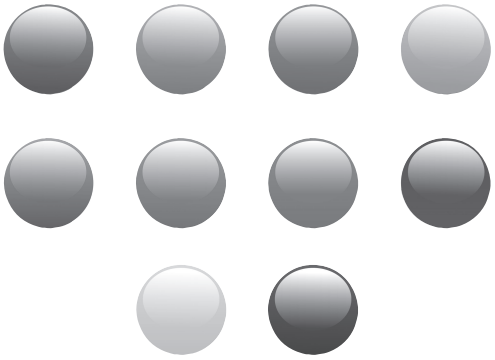

How many groups of 2?

5

ISBN: 978-0-521-74547-5
© Natasha Gillard 2012
Cambridge University Press
Photocopying is restricted under law and this material must not be transferred to another party.

8

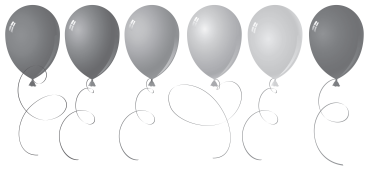

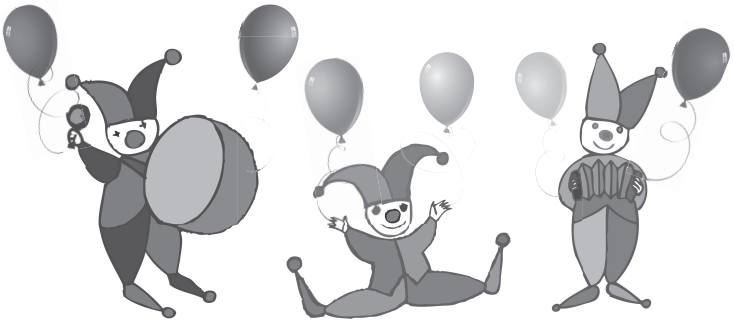

Share the balloons equally among the clowns.

9

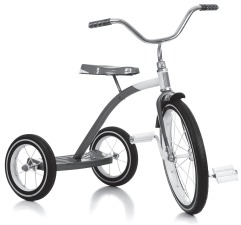

How many wheels on 4 tricycles? Draw more tricycles to work it out.

There are 12 wheels altogether.

Data

10 Each student drew their favourite vegetable:

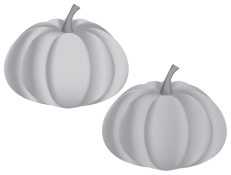

Pumpkin

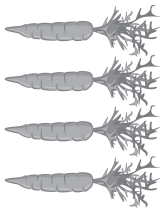

Carrots

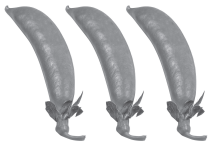

Snowpeas

a How many children like snowpeas? 3

b Which vegetable is most popular? Carrots

c Which vegetable is least popular? Pumpkin

ISBN: 978-0-521-74547-5
© Natasha Gillard 2012 Cambridge University Press
Photocopying is restricted under law and this material must not be transferred to another party.

Volume and capacity

11

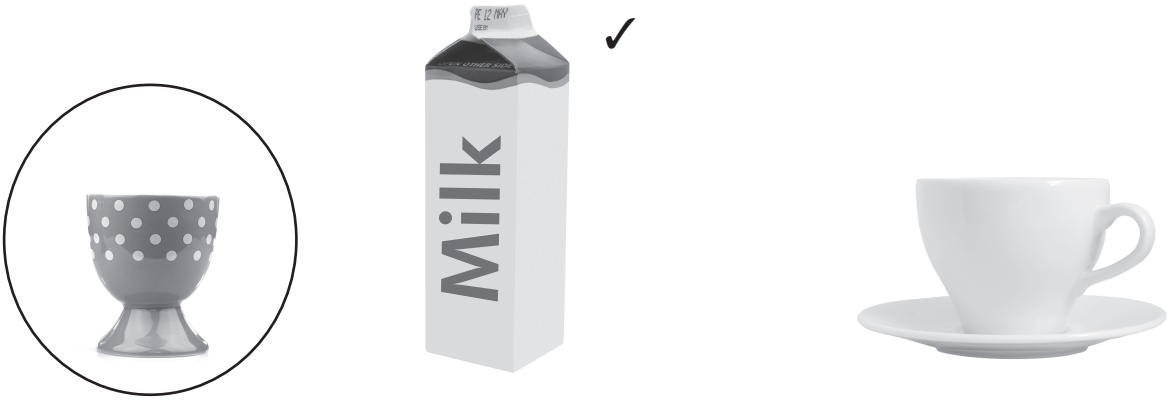

Circle the container that holds the least amount. Tick the one that holds the most.

12

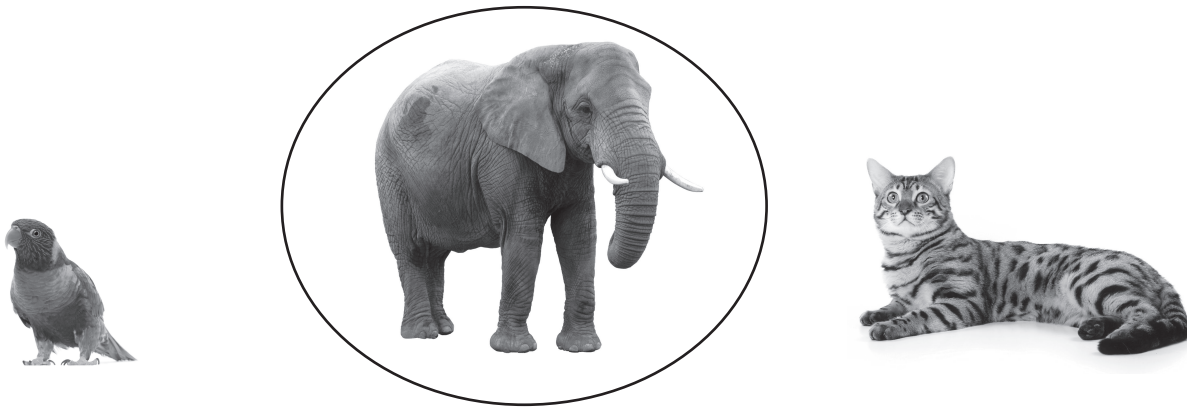

Circle the animal that takes up more space than a horse.

Mass

13

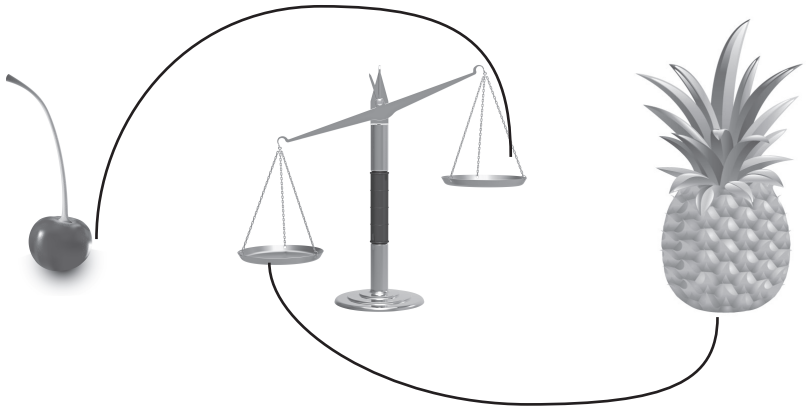

Draw a line to match a piece of fruit to each side of the balance.

ISBN: 978-0-521-74547-5
© Natasha Gillard 2012
Cambridge University Press
Photocopying is restricted under law and this material must not be transferred to another party.

Time

14 Circle the jobs that don't take a lot of time.

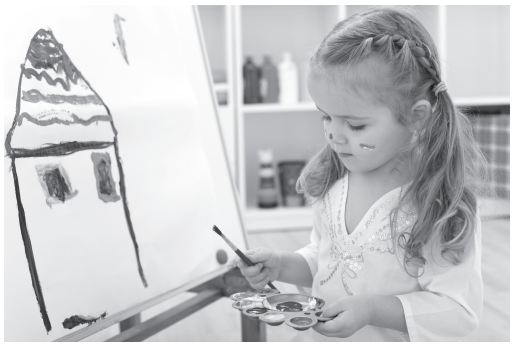

painting a picture

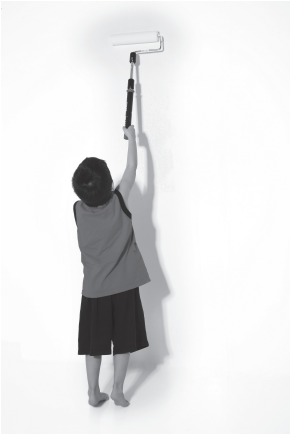

painting a wall

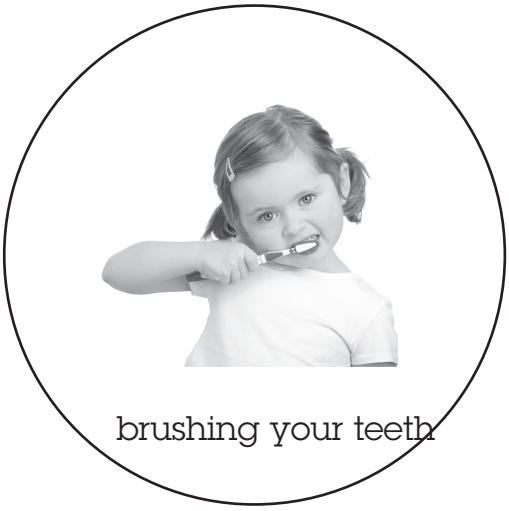

brushing your teeth

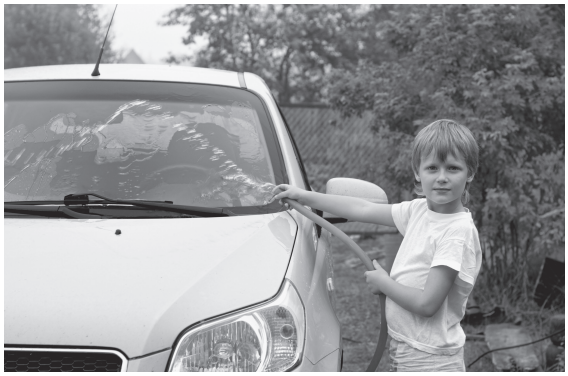

washing a car

15

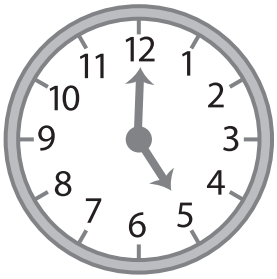

Jesse eats dinner at the time shown below. Write the time in the box.

5	o'clock

ISBN: 978-0-521-74547-5
© Natasha Gillard 2012 Cambridge University Press
Photocopying is restricted under law and this material must not be transferred to another party.

Shape

16

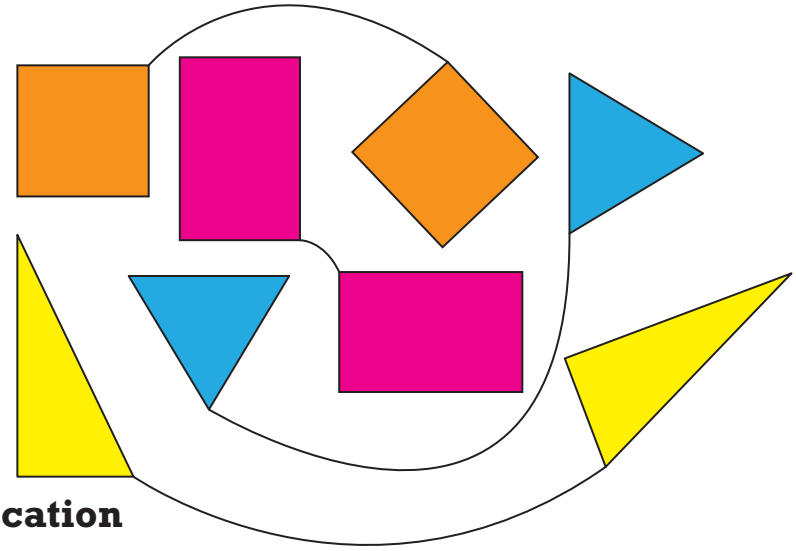

Find pairs of matching shapes and colour them in the same colour.

Location

17

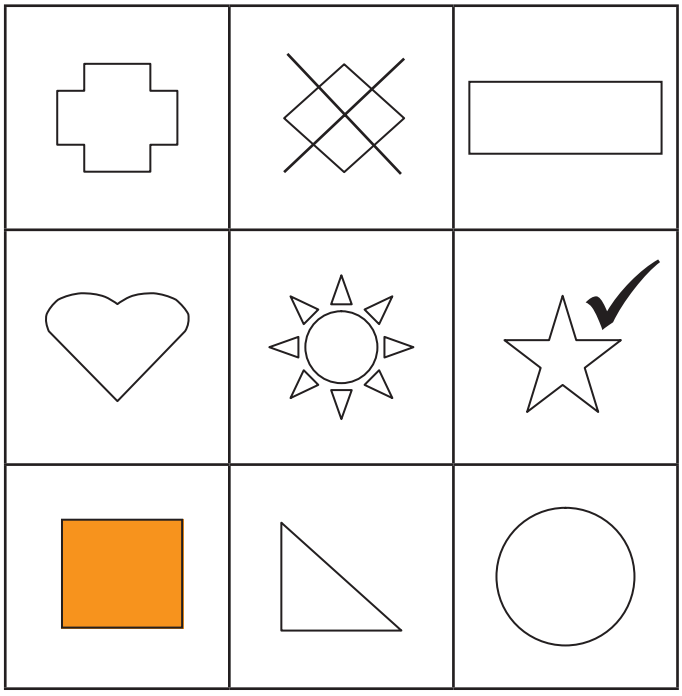

a Colour the shape below the heart.

b Cross the shape above the sun.

c Tick the shape in between the circle and the rectangle.

18

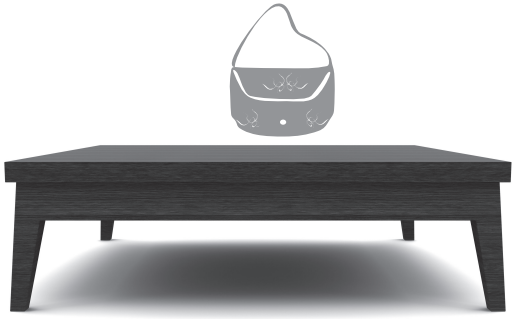

Draw a basket on a table and an apple in the basket.

ISBN: 978-0-521-74547-5
© Natasha Gillard 2012
Cambridge University Press
Photocopying is restricted under law and this material must not be transferred to another party.