BLM W1 Part A

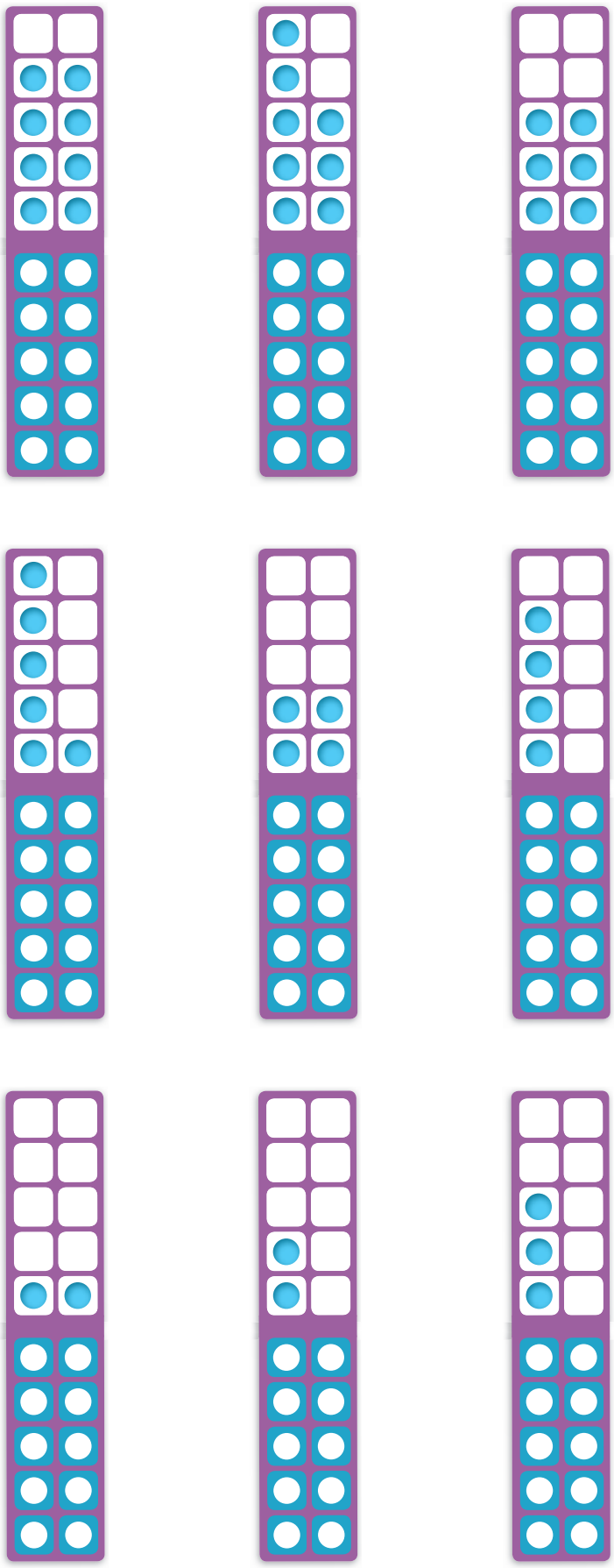

ISBN: 9780521745499

© Cambridge University Press 2012

BLM W1 Part B

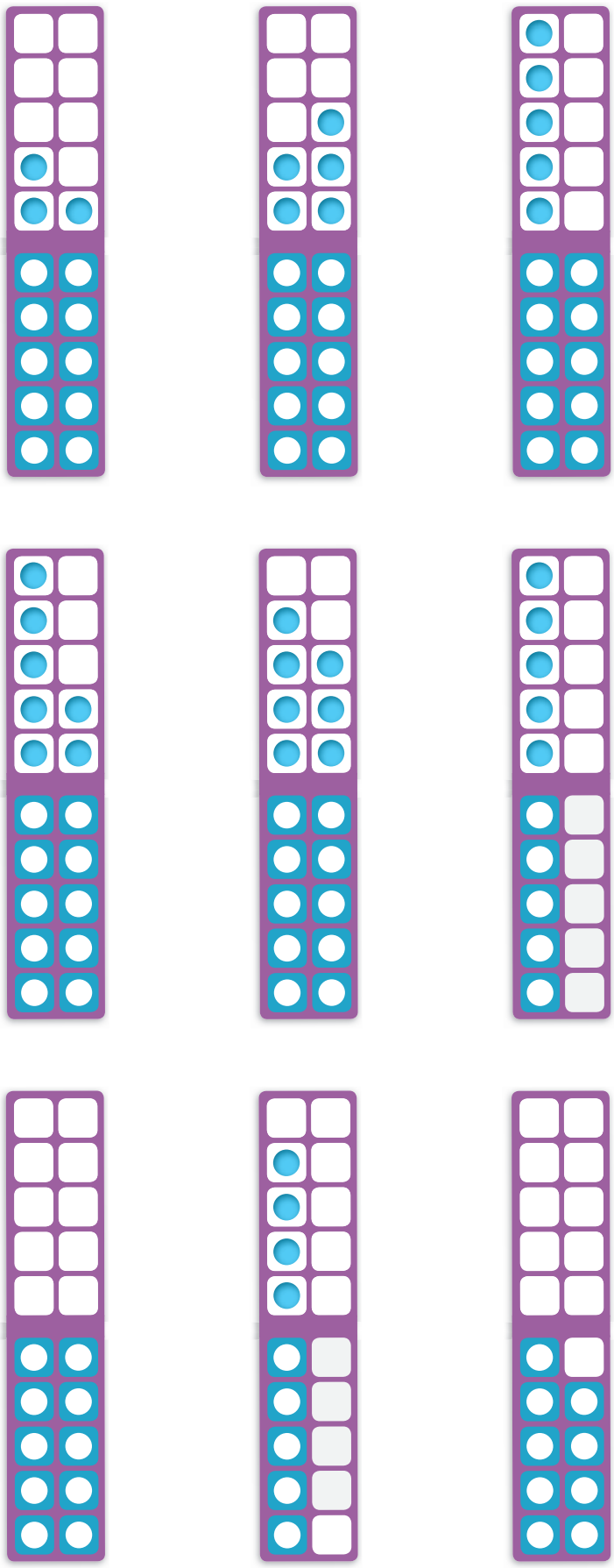

ISBN: 9780521745499

© Cambridge University Press 2012

ISBN: 9780521745499

© Cambridge University Press 2012

BLM W3 Part A

Floor A

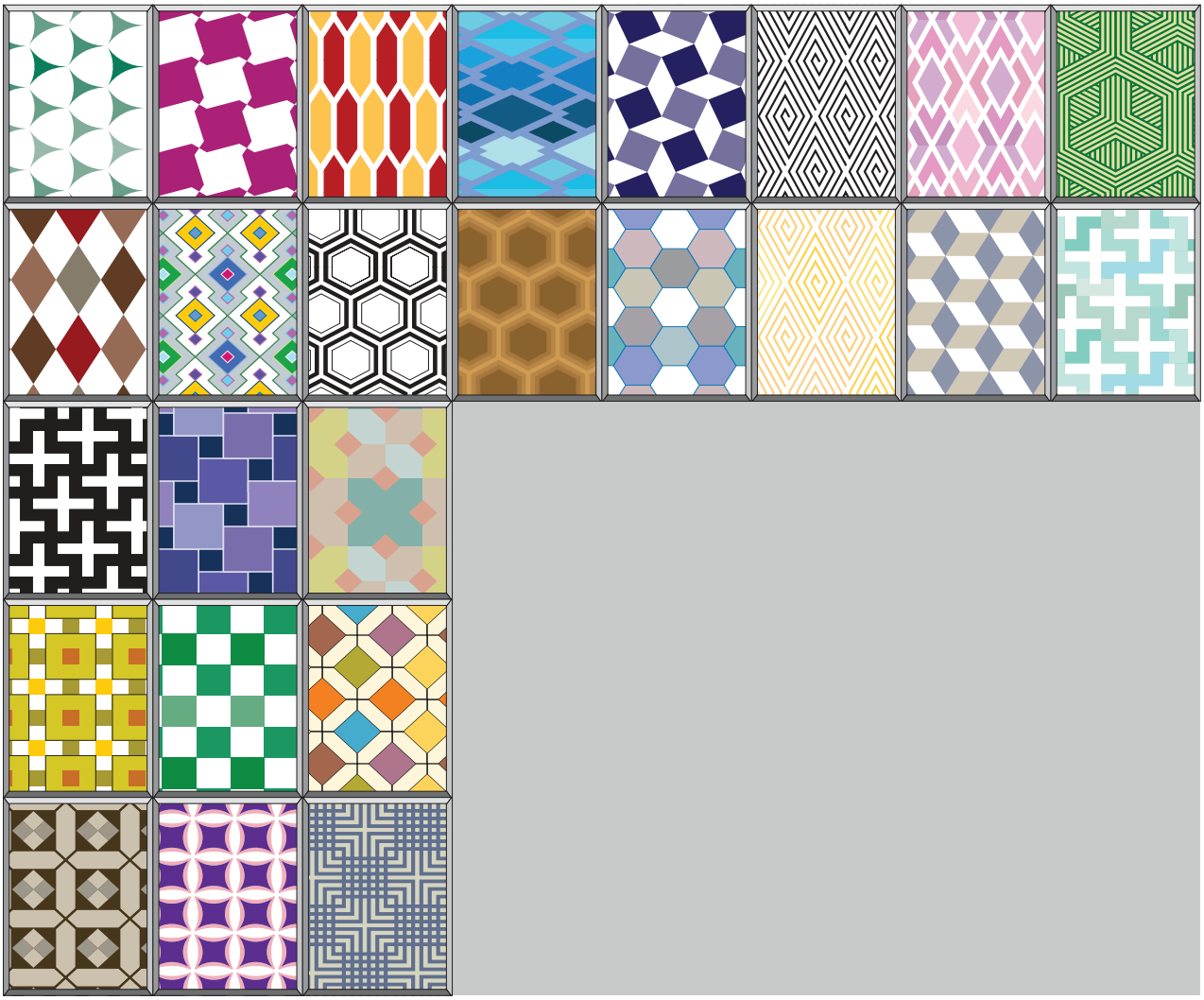

Floor B

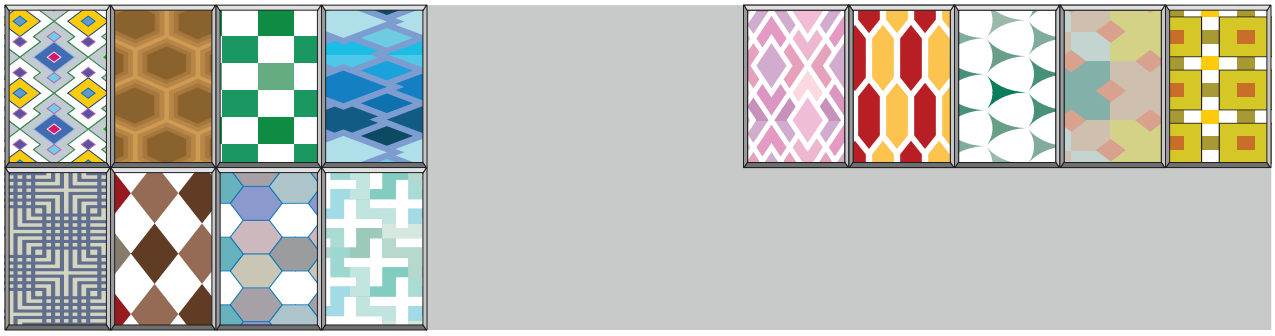

ISBN: 9780521745499

© Cambridge University Press 2012

BLM W3 Part B

Floor C

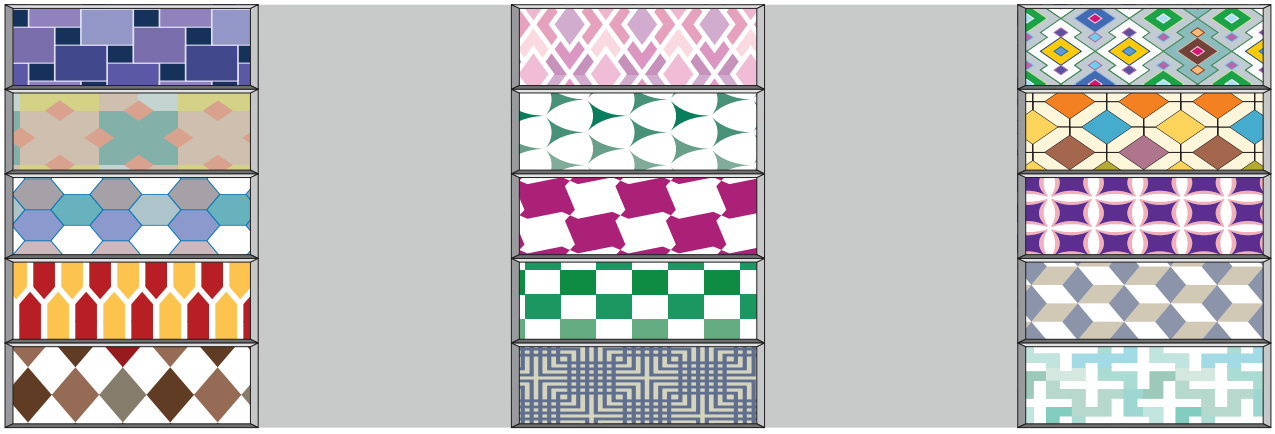

Floor D

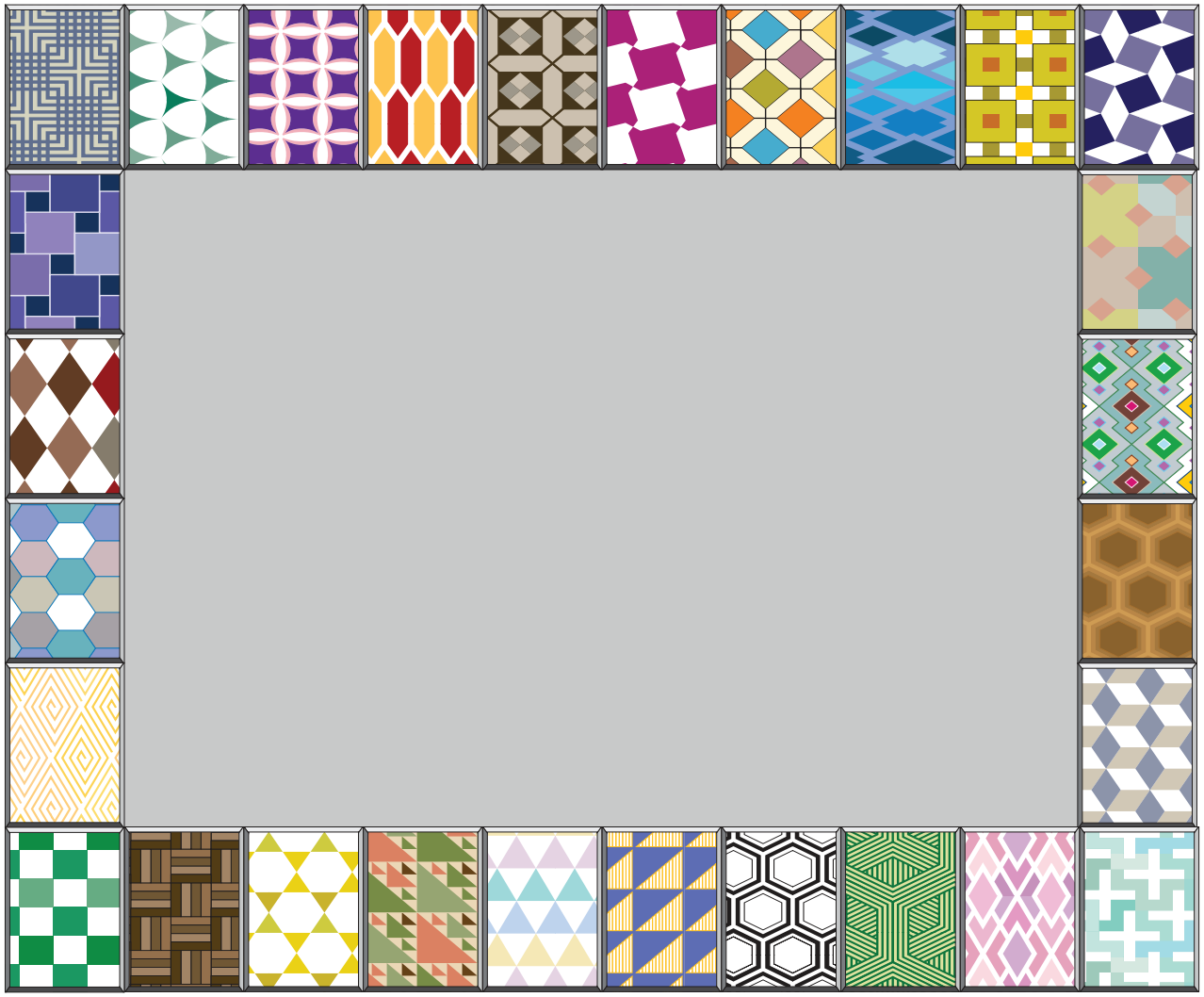

ISBN: 9780521745499

© Cambridge University Press 2012

Shape	1st place found	2nd place found
circle		
triangle		
rectangle		
hexagon		
rhombus		

Shape	1st place found	2nd place found
circle		
triangle		
rectangle		
hexagon		
rhombus		

ISBN: 9780521745499
© Cambridge University Press 2012

6 sides	
5 sides	
4 sides	
3 sides	

ISBN: 9780521745499
© Cambridge University Press 2012

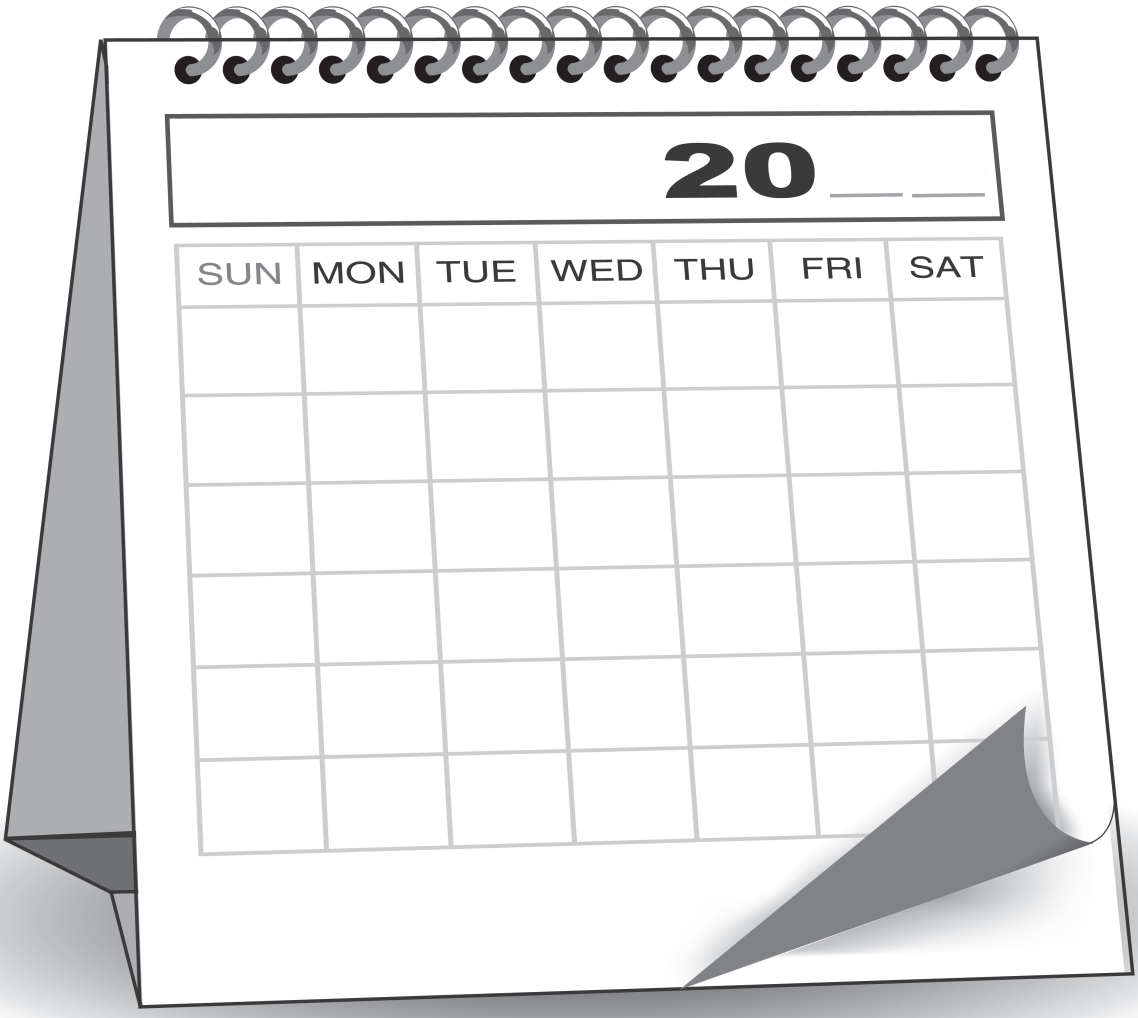

BLM W6

ISBN: 9780521745499
© Cambridge University Press 2012

BLM W7 Part A

To make a numeral flip book:
1. Copy BLM W7 Part D onto card (1 for each book).
2. Copy BLM W7 Parts A to C onto paper (3 of each page for each book).
3. Cut the paper numerals into separate number cards.
4. Make 3 piles of numbers sequenced 0 to 8.
5. Place each pile on top of a 9 and attach with staples.

6	7	8

ISBN: 9780521745499

© Cambridge University Press 2012

BLM W7 Part B

5
+
3

ISBN: 9780521745499

© Cambridge University Press 2012

BLM W7 Part C

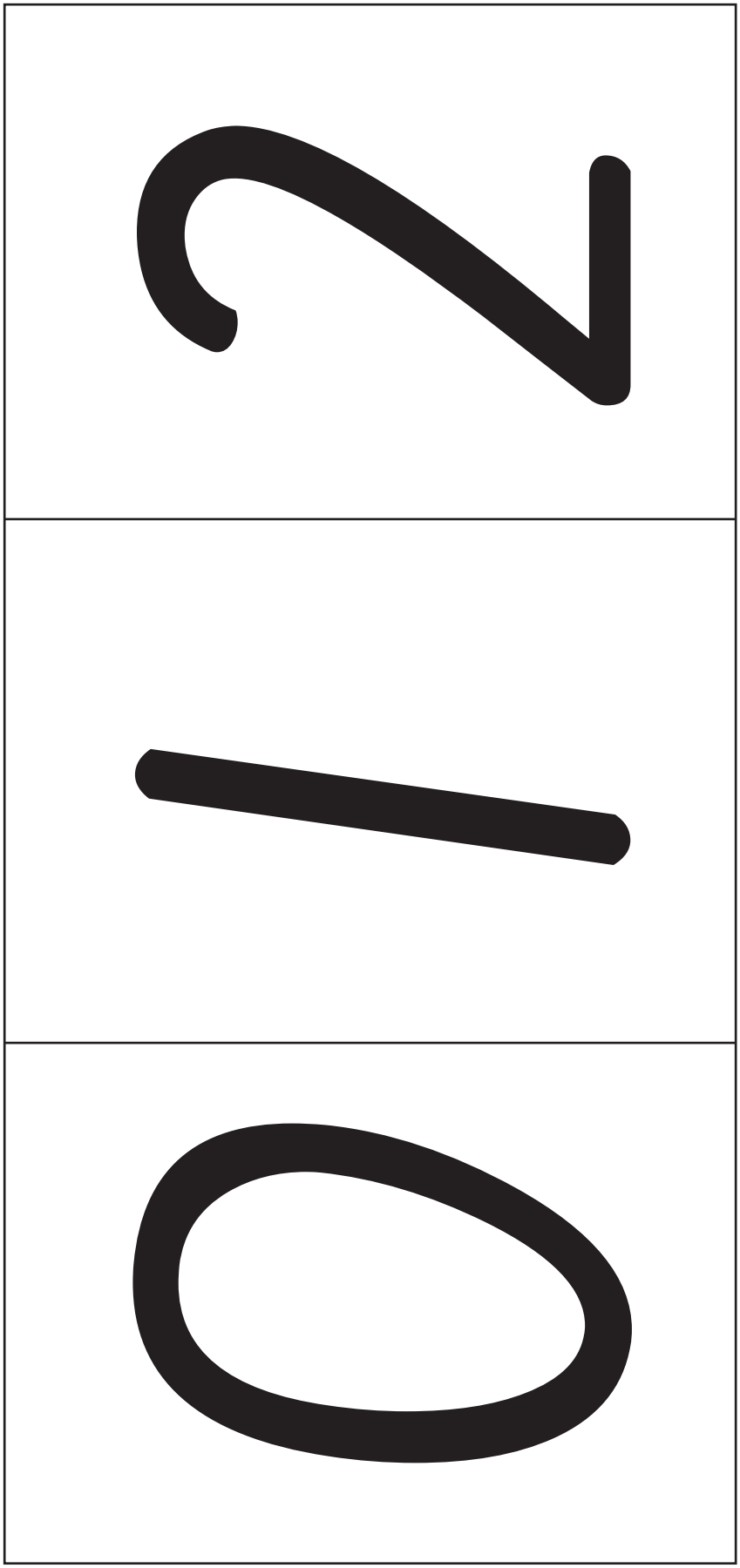

ISBN: 9780521745499

© Cambridge University Press 2012

BLM W7 Part D

Hundreds	Tens	Ones
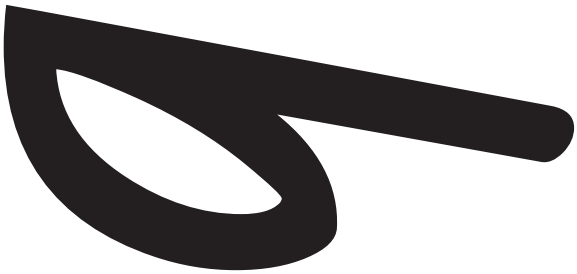	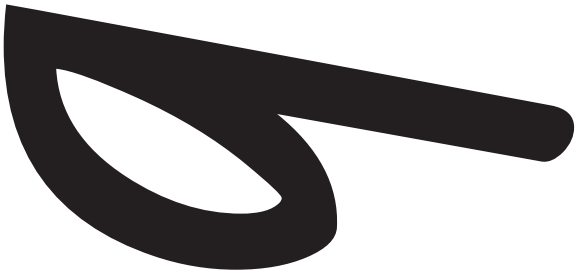	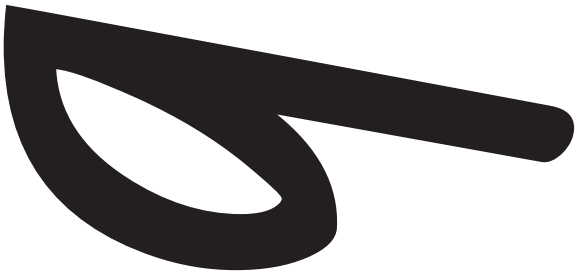

ISBN: 9780521745499

© Cambridge University Press 2012

BLM W8

1. Order the numbers in the boxes from:

a) largest to smallest.

65
85
25
75

_____ _____ _____ _____

b) smallest to largest.

94
49
105
1

_____ _____ _____ _____

c) smallest to largest.

136
171
155
192

_____ _____ _____ _____

d) largest to smallest.

162
106
205
156

_____ _____ _____ _____

2. Circle the **larger** number in each pair.

120 210	131 313	24 123
94 49	107 170	147 174

ISBN: 9780521745499
© Cambridge University Press 2012

Use colour to show these numbers. Red=1 Blue=10 Yellow=100

92	
243	
154	
417	
190	
403	

ISBN: 9780521745499

© Cambridge University Press 2012

BLM W10 Part A

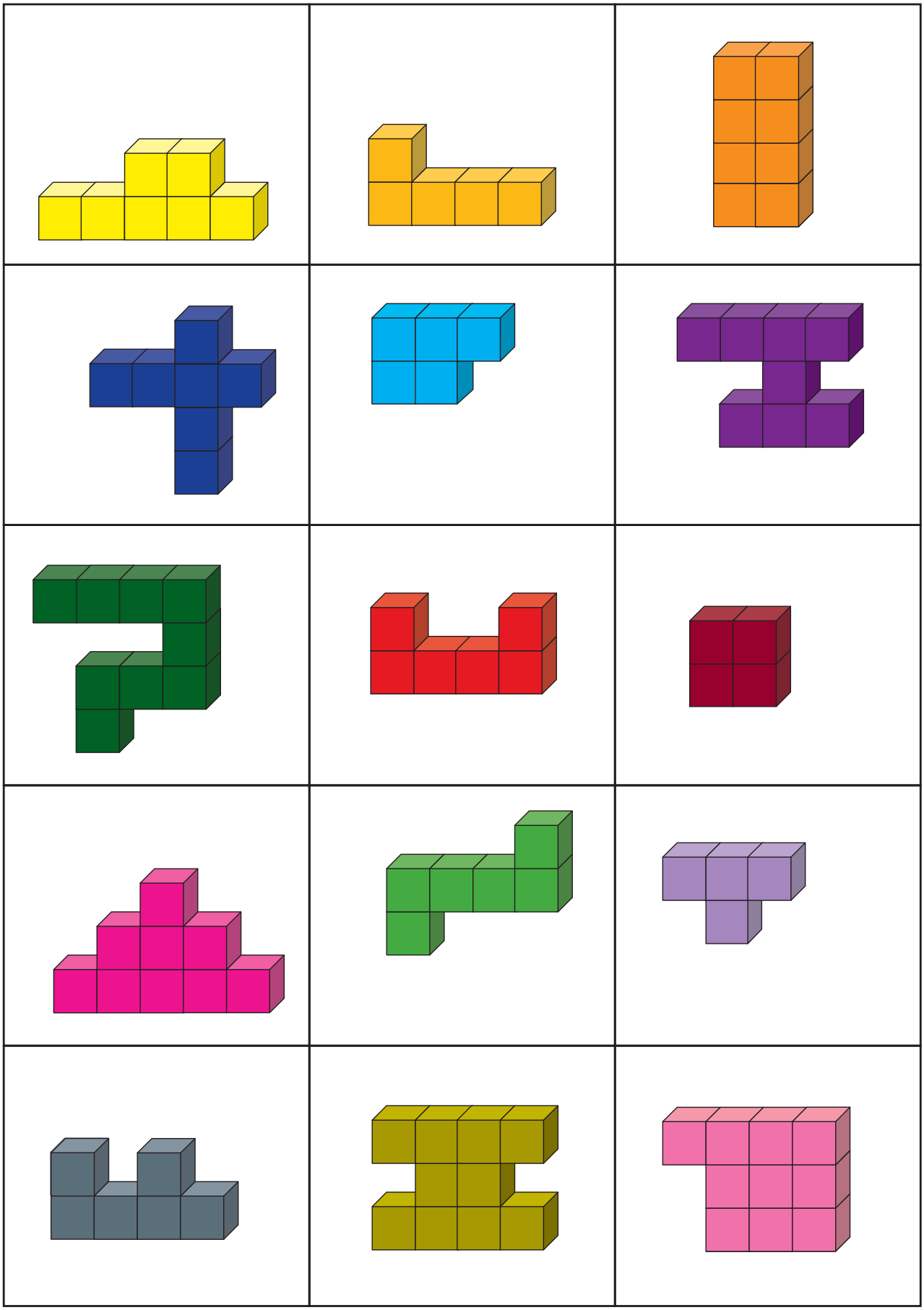

ISBN: 9780521745499

© Cambridge University Press 2012

BLM W10 Part B

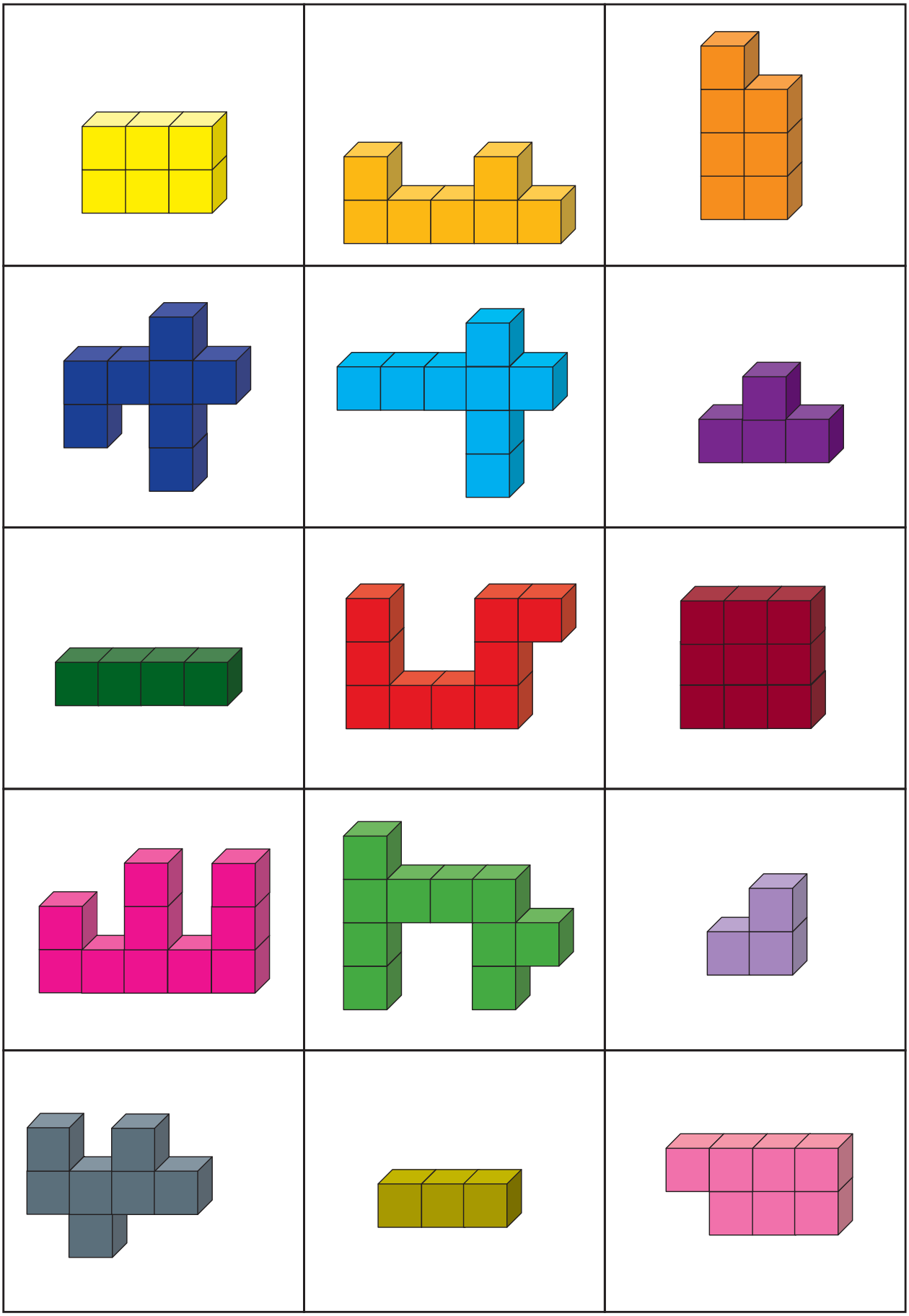

ISBN: 9780521745499

© Cambridge University Press 2012

BLM W11

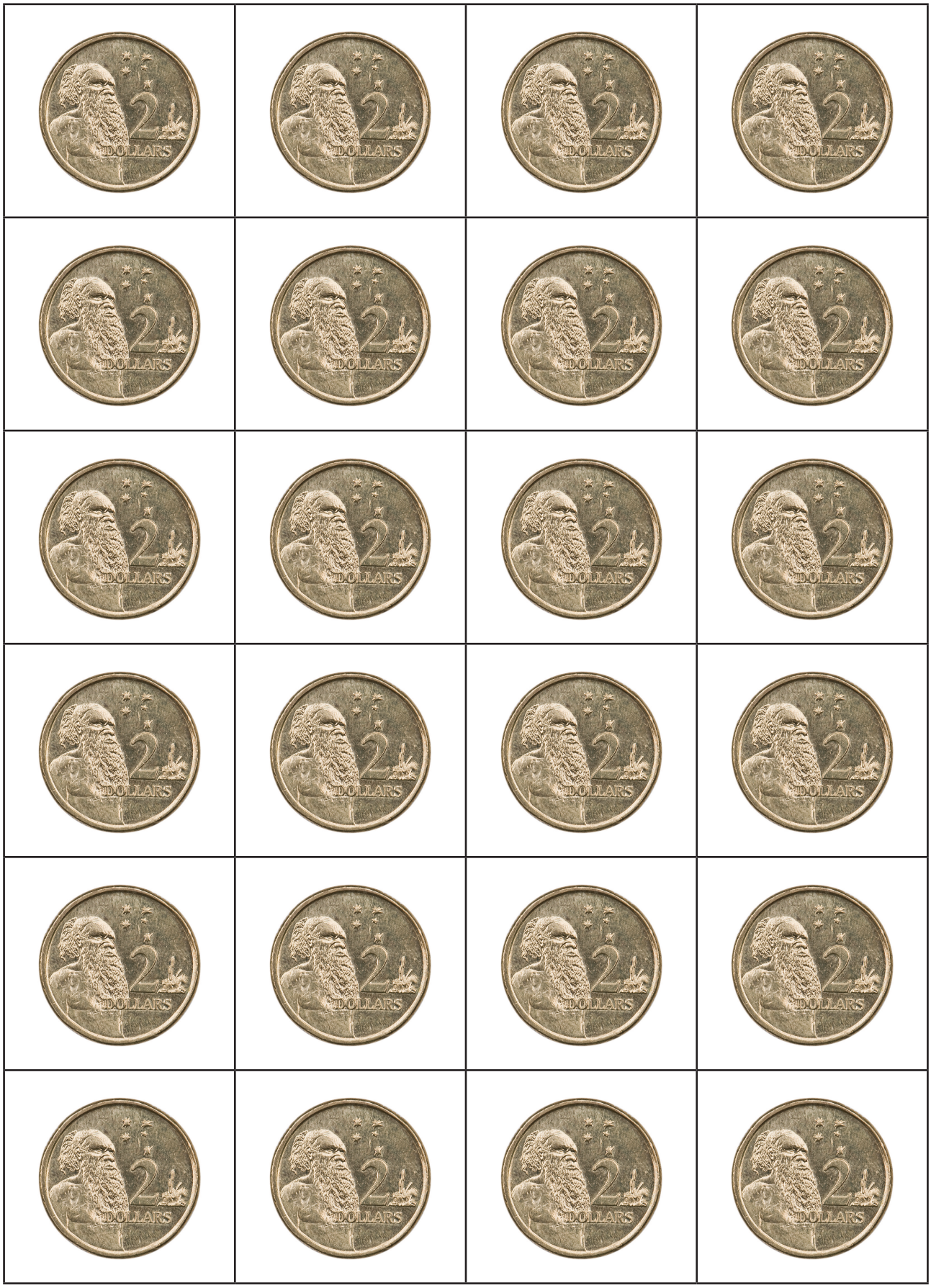

ISBN: 9780521745499

© Cambridge University Press 2012

Number of Family Members

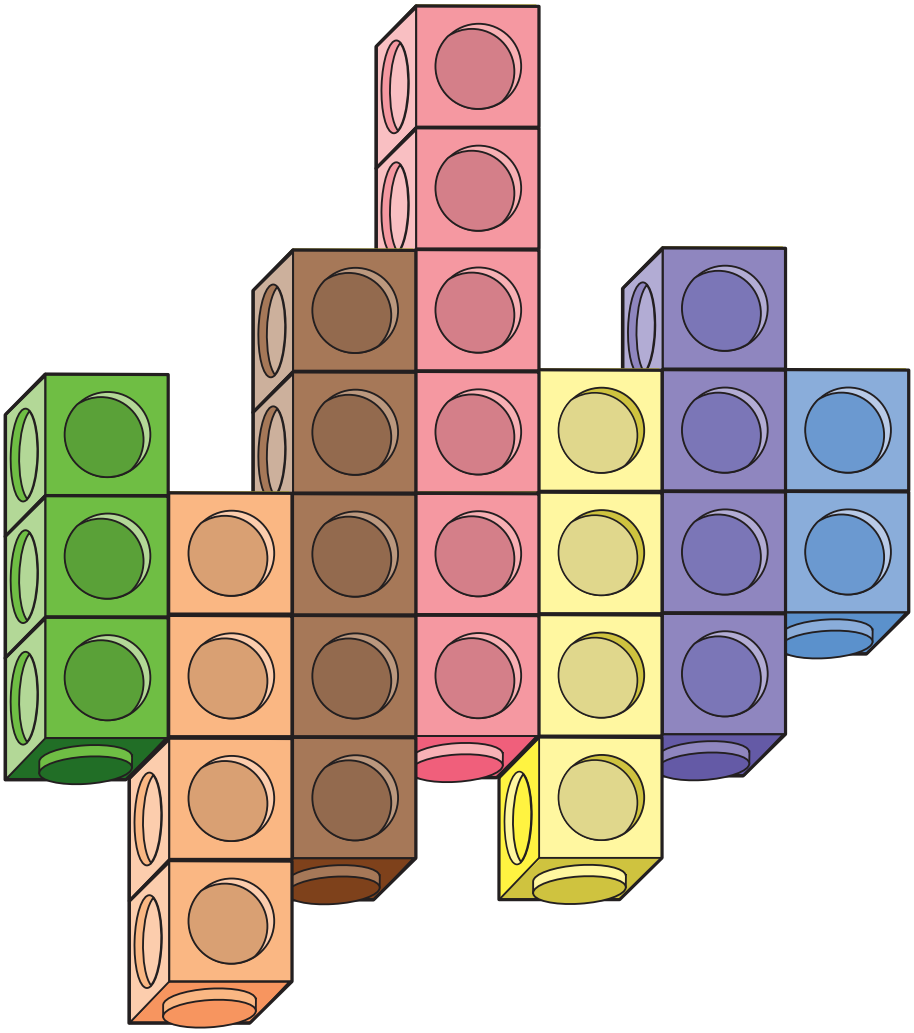

ISBN: 9780521745499

© Cambridge University Press 2012

Favourite Zoo Animal

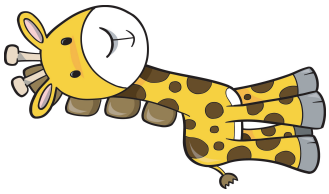

giraffe

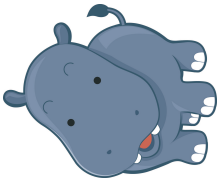

hippo

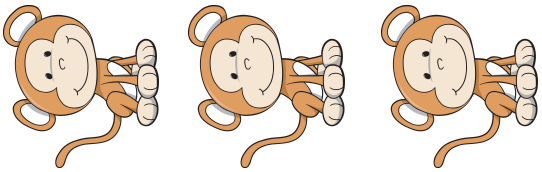

monkey

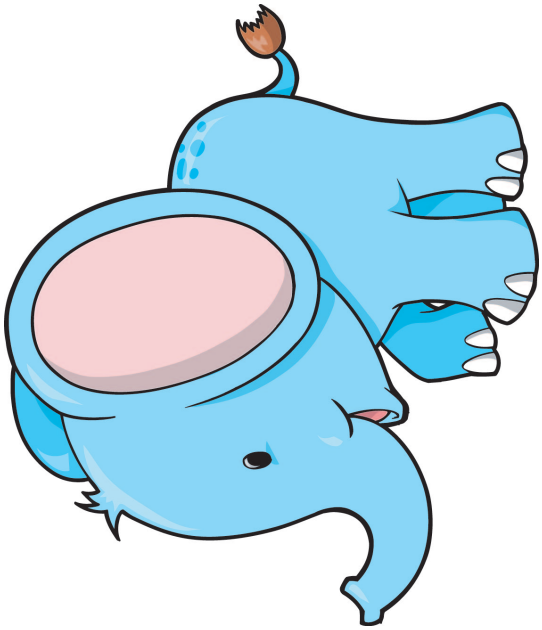

elephant

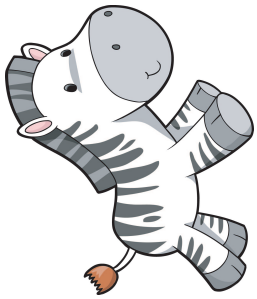

zebra

ISBN: 9780521745499

© Cambridge University Press 2012

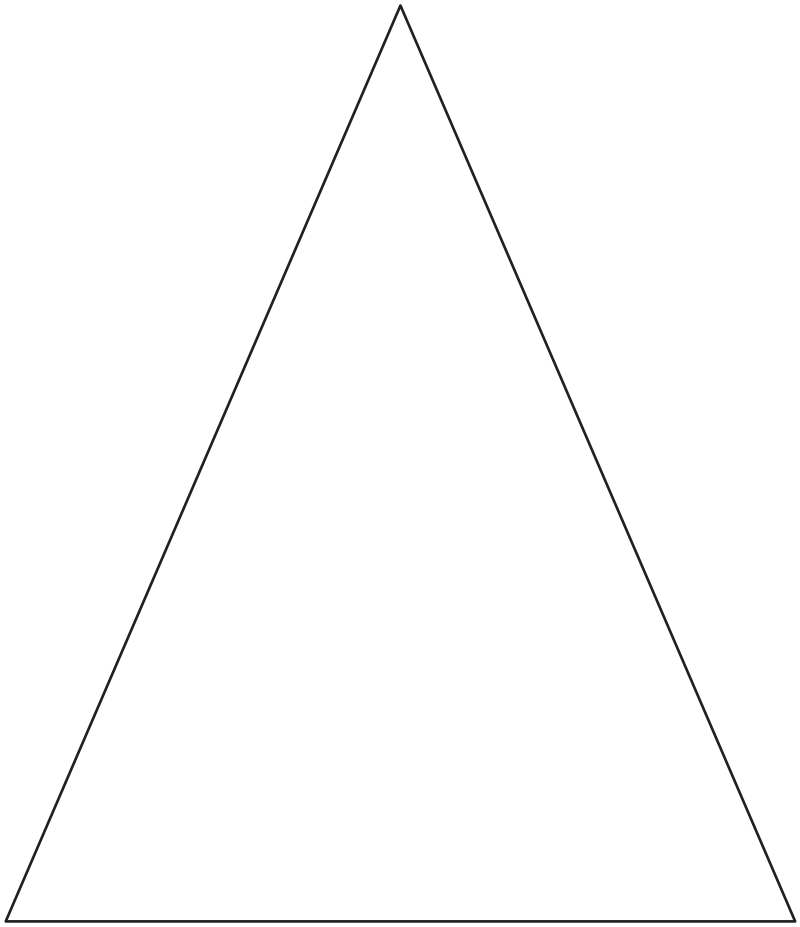

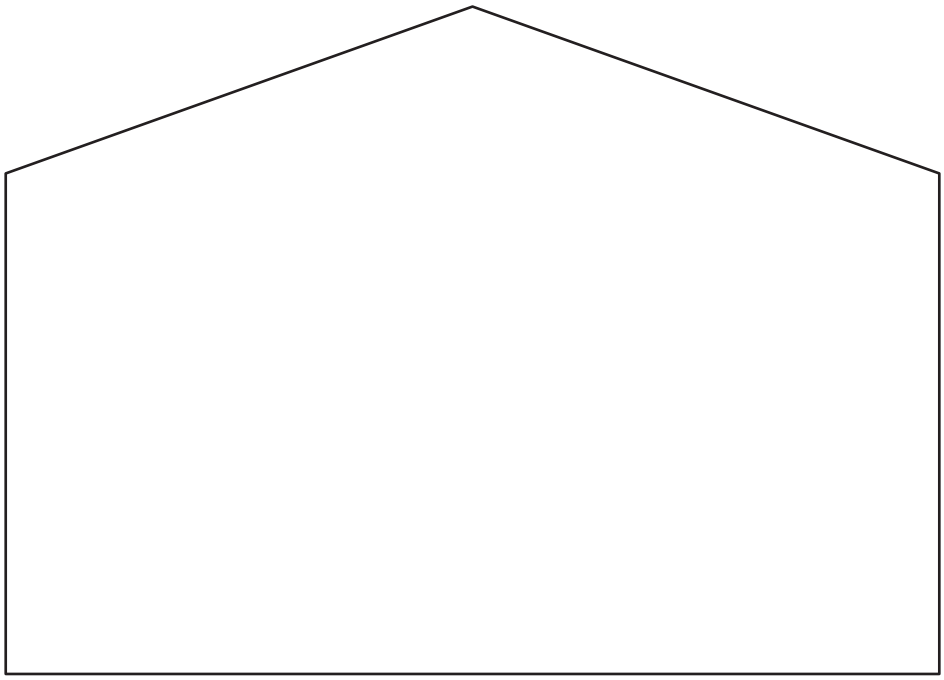

ISBN: 9780521745499

© Cambridge University Press 2012

5	6	7
8	9	

ISBN: 9780521745499
© Cambridge University Press 2012

Place value chart

Hundreds	Tens	Ones

ISBN: 9780521745499
© Cambridge University Press 2012

I have 6 faces that are identical and 12 edges.	I have 2 circles as faces at both ends of me.	I have 4 triangular faces and a square for a base.
I have one circle as a face and I reach to a point.	I have 5 corners only.	I am a round shape with no corners at all.
I have 6 faces that are rectangles.	I only have 2 edges.	I have a curved surface between 2 circle faces.
I have a square as a base and my other 4 faces reach a point.	I have 6 squares as faces and 8 corners.	I have 1 edge and 1 corner.

ISBN: 9780521745499
© Cambridge University Press 2012

BLM W18

16 28 19 20

Tens	Ones

25 13 18 21 23

Tens	Ones

ISBN: 9780521745499

© Cambridge University Press 2012

BLM W19

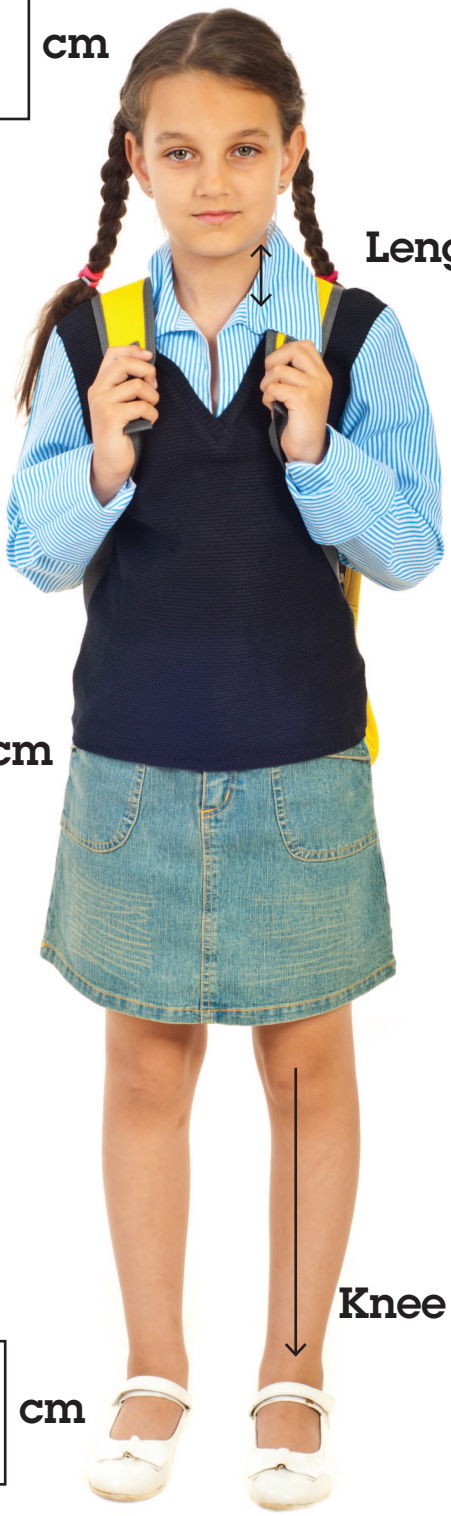

Around head ☐ cm

Length of neck ☐ cm

Shoulder to wrist ☐ cm

Knee to ankle ☐ cm

Around ankle ☐ cm

ISBN: 9780521745499

© Cambridge University Press 2012

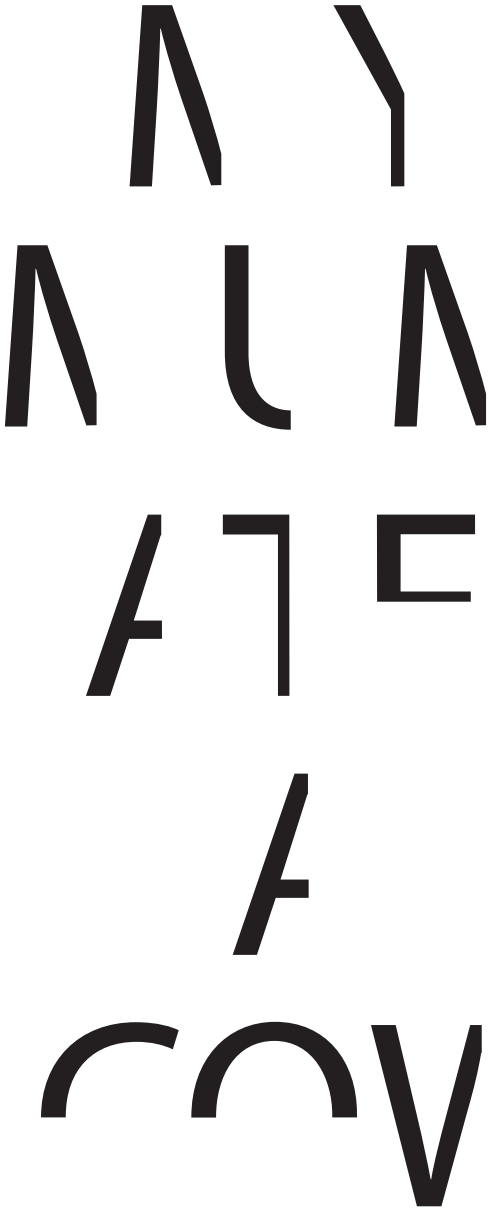

ISBN: 9780521745499

© Cambridge University Press 2012

BLM W21

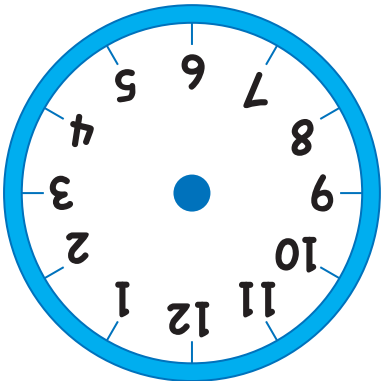

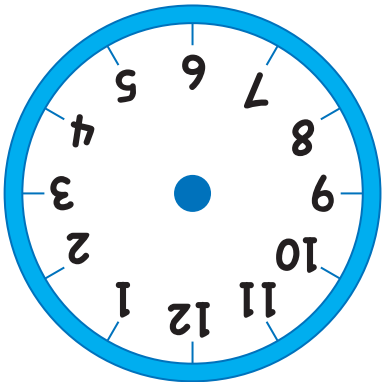

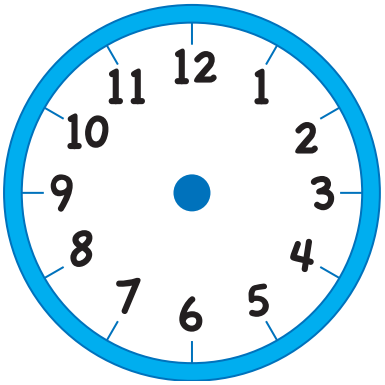

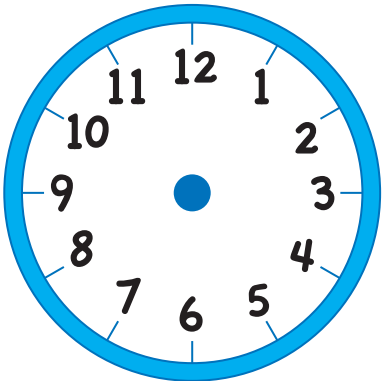

ISBN: 9780521745499

© Cambridge University Press 2012

Number of books read in the Bellbird State School read-a-thon

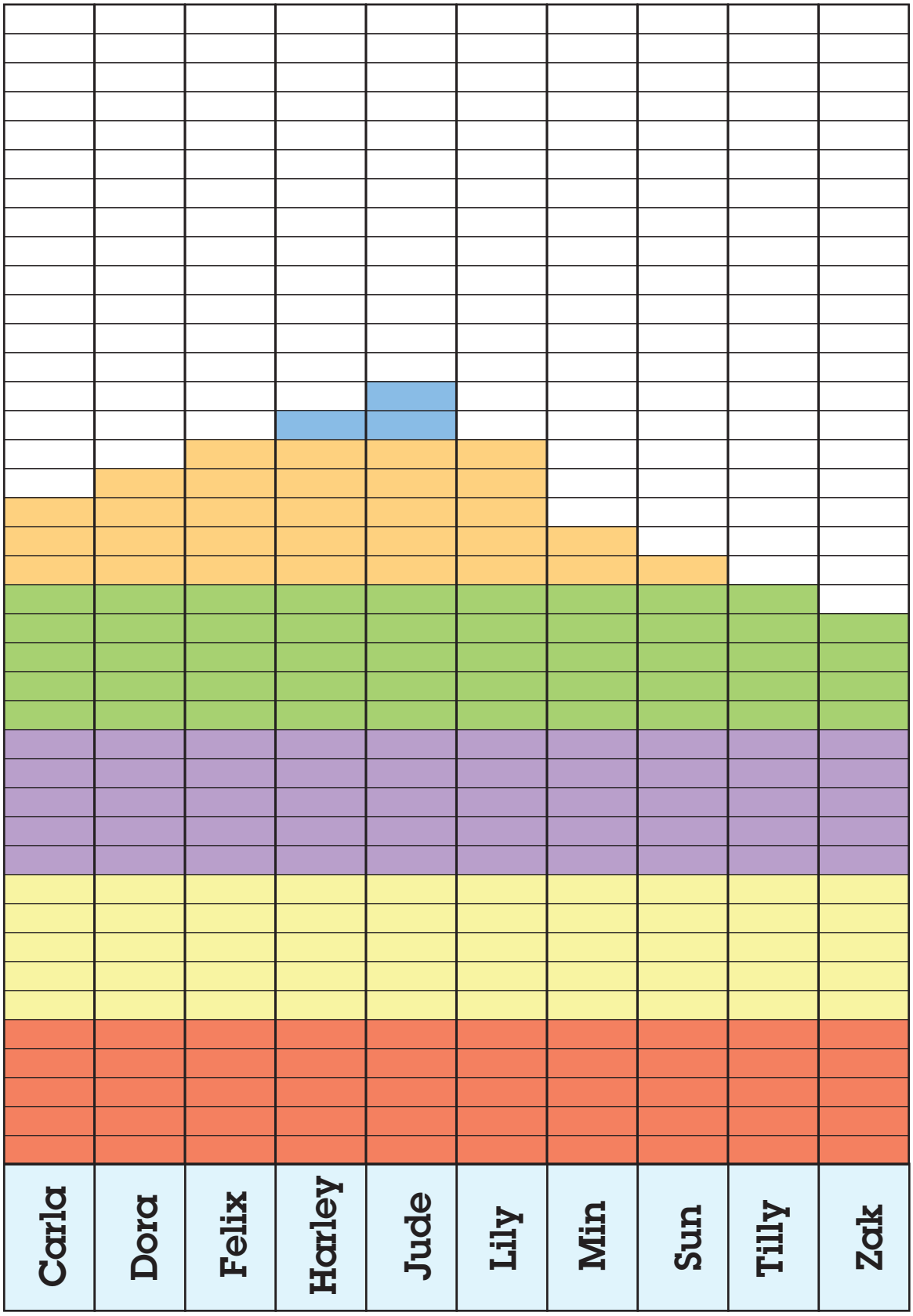

ISBN: 9780521745499

© Cambridge University Press 2012

$2 \times 5 =$ ___

$10 \div 2 =$ ___

$3 \times 10 =$ ___

$30 \div 10 =$ ___

$15 \times 2 =$ ___

$25 \div 5 =$ ___

$5 \times 5 =$ ___

$15 \div 1 =$ ___

ISBN: 9780521745499

© Cambridge University Press 2012

Number on calculator	How many horizontal lines?	How many vertical lines?
1		
2		
3		
4		
5		
6		
7		
8		
9		
0		

Number on calculator	How many horizontal lines?	How many vertical lines?
1		
2		
3		
4		
5		
6		
7		
8		
9		
0		

ISBN: 9780521745499
© Cambridge University Press 2012

BLM W25

Mai 118 cm

Nina 125 cm

Claire 119 cm

Norah 117 cm

Monica 122 cm

Shaun 127 cm

Rosie 132 cm

Archie 120 cm

Justin 119 cm

Lim 122 cm

Chien 118 cm

Camilla 116 cm

Andrew 116 cm

Lisa 123 cm

Elise 114 cm

Danica 120 cm

Cody 121 cm

Ingrid 126 cm

Lara 117 cm

Tobias 117 cm

Thomas 125 cm

Kai 126 cm

Aiden 117 cm

Akram 118 cm

ISBN: 9780521745499

© Cambridge University Press 2012